Name:_____

Subtraction within 10

Cross out the objects to solve the sums.

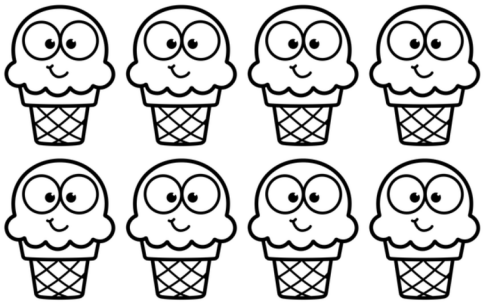

8 - 4=_____

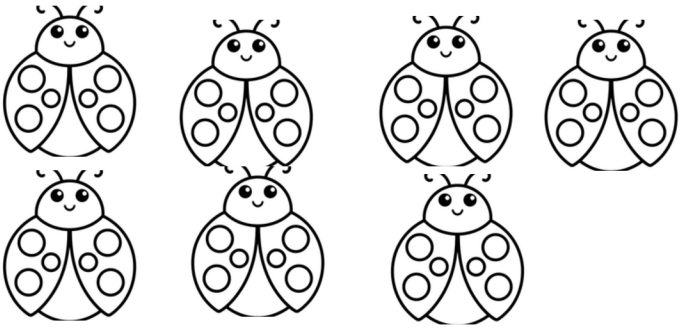

7 - 1=_____

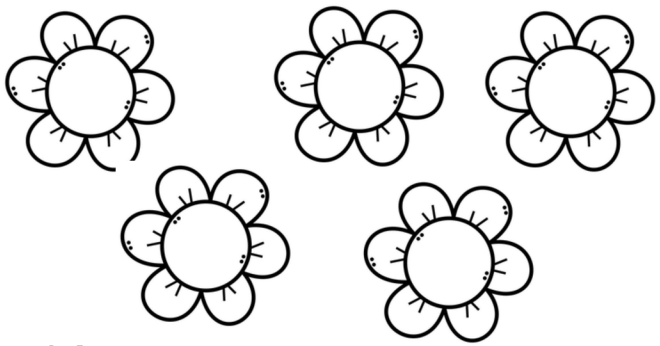

5 - 3=_____

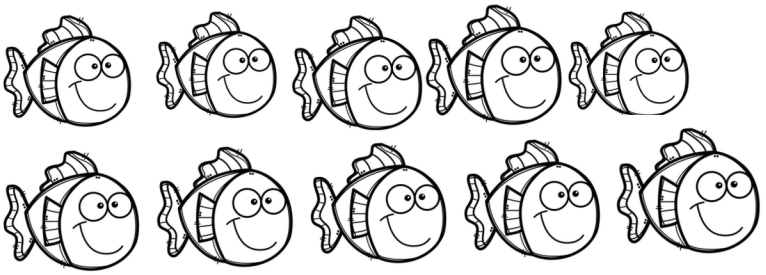

10 - 4=_____

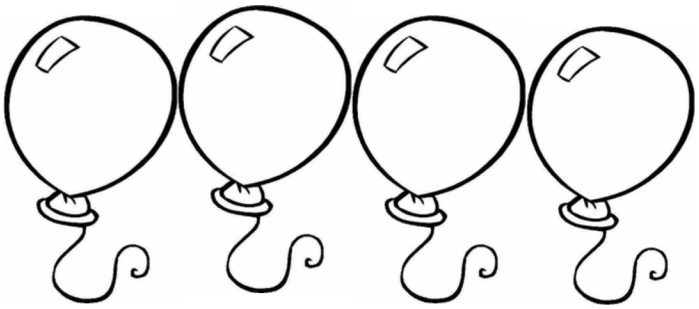

4 - 4=_____

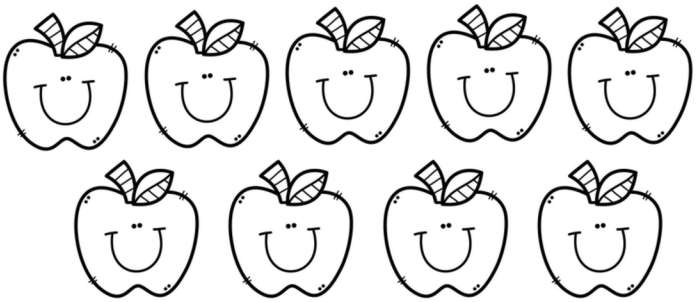

9 - 6=_____

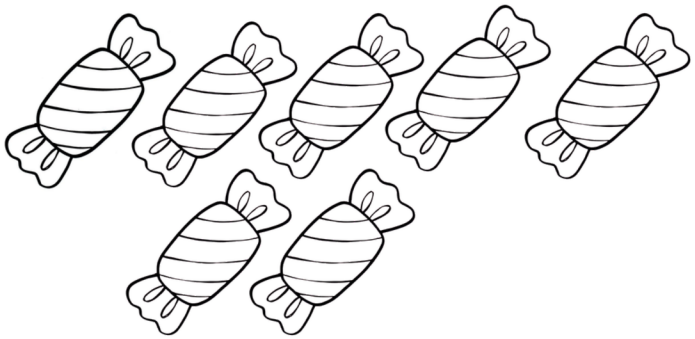

7 - 6=_____

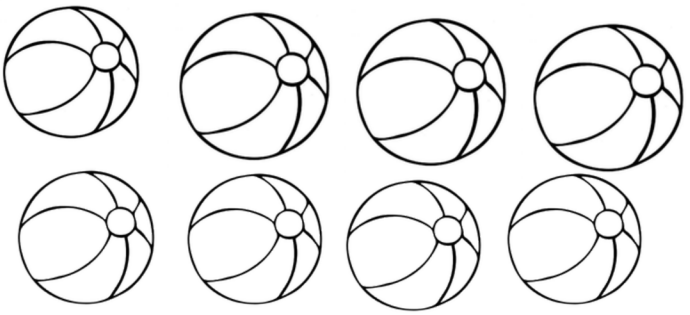

8 - 8=_____