Name:_____ Date:_____

Count the Sides

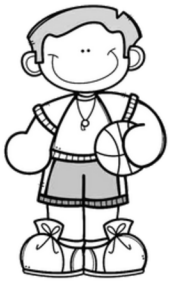

Count the sides of each shape and circle the matching numbers.

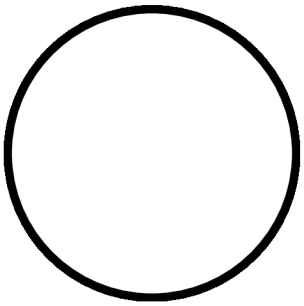 1 0 3	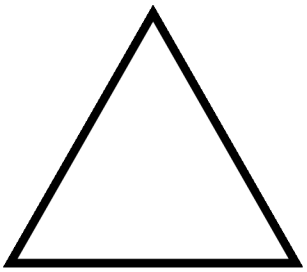 3 4 2	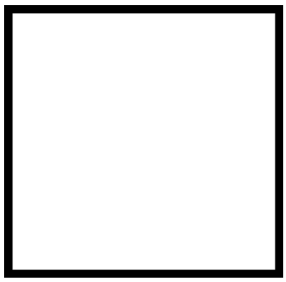 1 4 2
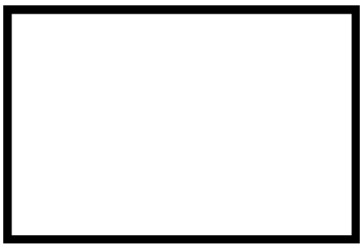 1 4 5	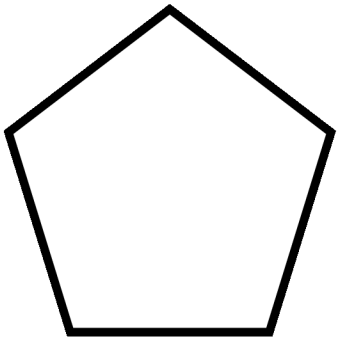 5 4 6	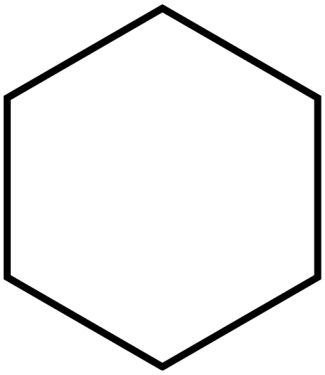 2 6 0
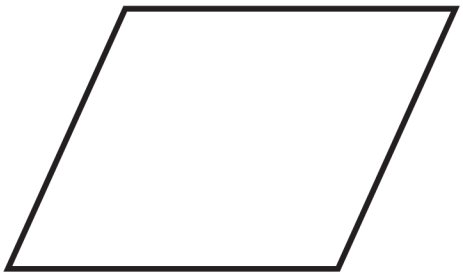 4 9 5	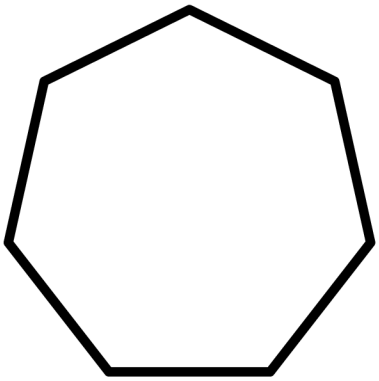 1 7 9	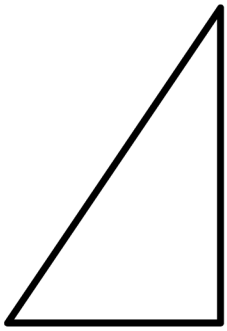 2 3 0